Aff. No. - 531572
Aff. to C.B.S.E. New Delhi
Delhi Road, Near Flyover, Ch. Dadri
Mob.8708451933, 9991038930 I apsdadri@gmail.com

APS SR. SEC. SCHOOL

Builds Strong Minds ...

My Winter Vacation Work

Winter Vacation Start From 1/01/2024 To 15/01/2024

Class- 5th

Subject- English

Read the passage and answer the questions below.

(Our Friendly Neighbours)

My name is Maria and I live in Mumbai with my grandparents, parents, and my naughty younger brother. Our neighbours are the Naiks, who live in the penthouse. They have a pet, the friendly Beagle, named Oliver. Mr Naik always takes Oliver for a walk in the morning and comes back with little goodies for my brother and me. Mrs Naik is a great cook and whenever they cook anything the aroma floods our house and all of us keep dreaming what it is. Their children are married and live outside Mumbai.

One day, my mom was unwell and had to be hospitalised for a few days, my dad was wondering how to manage food for us. The Naiks came home and told my parents not to worry and they will manage our kitchen. Everyday, they used to come to our house in the morning by 6. 30 am and make our breakfast & lunch, which was always something different and tasty. They used to cook dinner at their home and send it to us. My grandparents also love their cooking.

My dad told me that time, it is a great virtue to help one another at times of need which I will always remember thanks to the Naiks.

1. How many people are there in Maria's house?

2. Where were the Naiks living?

3. Who was hospitalised and what was the issue because of that?

4. What did Maria learn from this incident?

5. Write down 3 good qualities you think one should have.

Choose the correct homophone by clicking on it

1. My mother read me a _____ (tale / tail).
2. My sister _____ (one / won) the first prize
3. The _____ (which / witch) flew away on he broom.
4. Ria _____ (maid / made) her bed this morning
5. Ajay _____ (road / rode) his bike on the street.
6. A young _____ (deer / dear) ran into the woods.
7. There are seven days in a _____ (weak / week)
8. I want to _____(meet / meat) you at the park.
9. The _____ (sun / son) shines during the day.
10. The _____ (maid / made) cleans the house.

Fill in the Blanks with correct prepositions :-

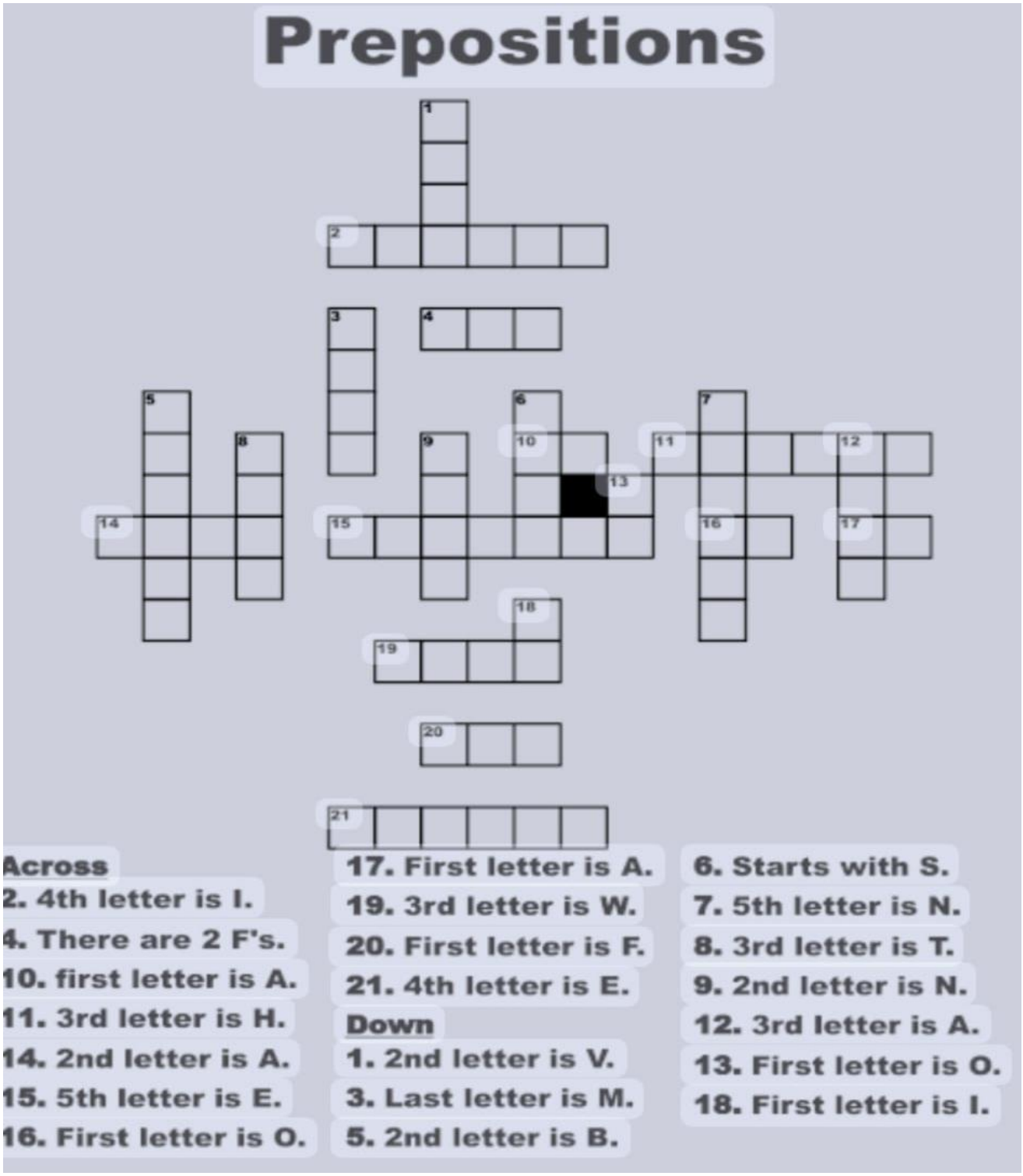

PUNCTUATION PARTY

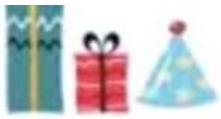

Rewrite the following sentences using the correct punctuation marks and capitalization.

1.

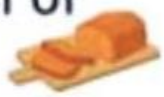

mom is baking some cookies muffins and a loaf of bread for the new years party

_____

_____

2.

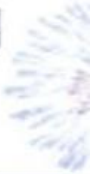

as soon as the clock struck twelve the kids cheered and said happy new year

_____

_____

3.

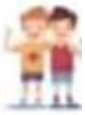

ivan and i will meet our grandparents on new years eve.

_____

_____

4.

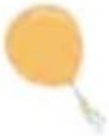

can you please help me decorate the room

_____

_____

5.

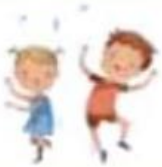

woohoo i am so excited to meet everyone

_____

_____

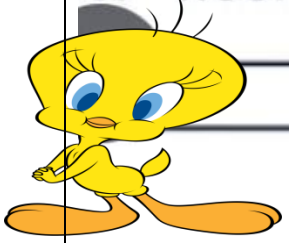

Write a brief story with the help of these pictures (100 – 150 words)

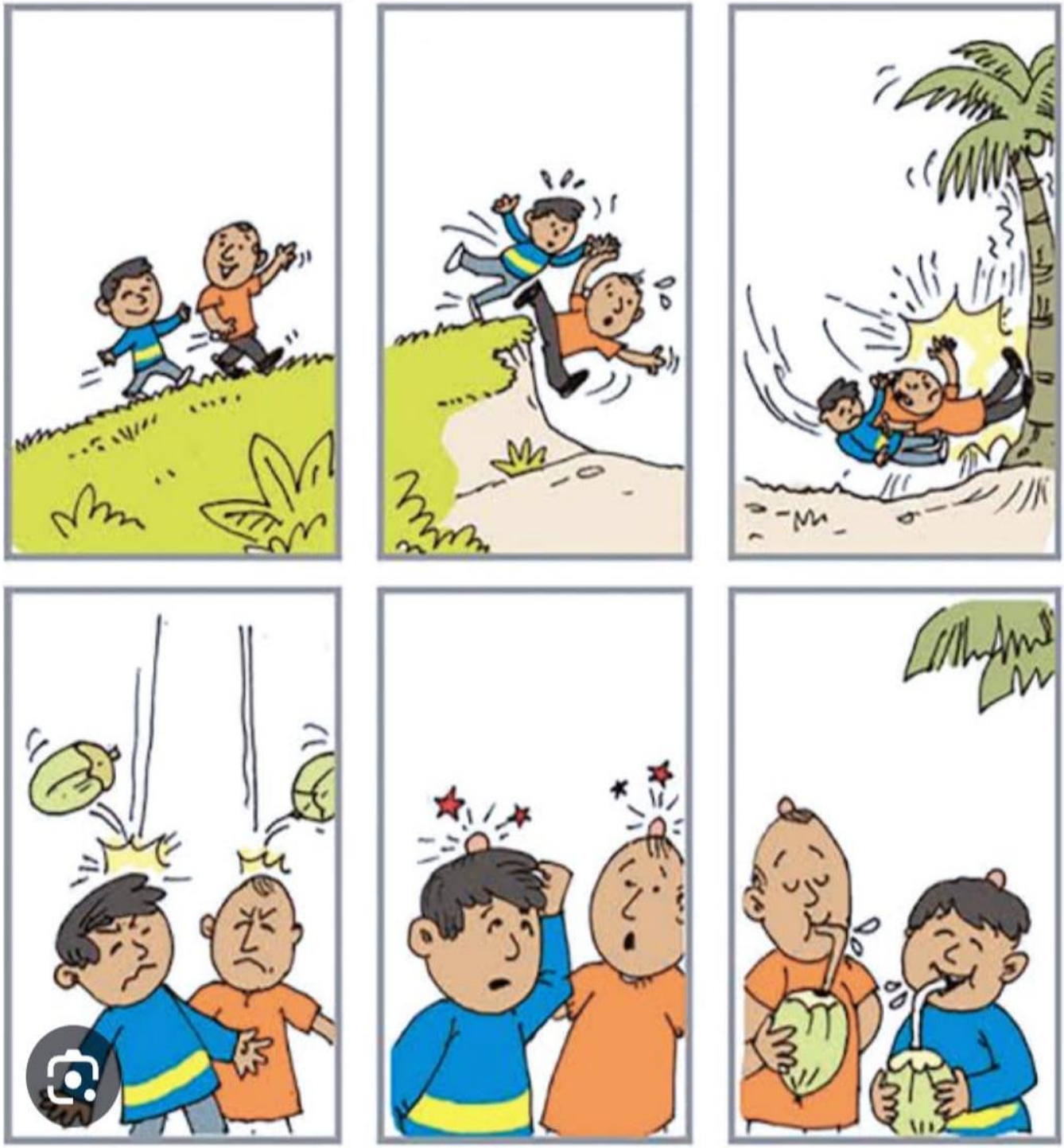

Complete the sentences choosing appropriate correlative conjunctions from the options given.

1) The cookies are _____ homemade _____ yummy. (not only...but also/such...that)

2) Charlotte plans to visit the Netherlands _____ in March _____ in April. (no sooner...than/either...or)

3) Do you know _____ Jess _____ Nat is coming for swimming practice? (whether...or/scarcely...when)

4) _____ Rachel _____ her sister could speak Spanish fluently. (Hardly...when/Neither...nor)

5) My sister likes to play _____ the piano _____ the guitar. (both...and/as...so)

6) _____ the shirt _____ the sweater are sold at $19.99 at the new store. (Both...and/Either...or)

7) I would _____ go parasailing _____ spend time scuba diving. (rather...than/whether...or)

8) _____ Alex shows up _____ not, we will start at 6 a.m. tomorrow. (Neither...nor/Whether...or)

Learning Home work

- **Day 1. Learn lesson 11 complete .**
- **Day 2. Learn new words and word meanings of lesson 12**
- **Day 3. Learn short question answers and textual question answers of lesson 12**
- **Day 4. Learn new words and word meanings of lesson 13**
- **Day 5. Learn short question answers and text question answers of lesson 13**
- **Day 6. Learn lesson 14 complete**
- **Day 7. Learn paragraph on "Our State Haryana"**
- **Day 8. Learn forms of verbs (1 to 25)**
- **Day 9. Learn forms of verbs (26 to 50)**
- **Day 10. Learn definitions of the following conjunctions, prepositions & sentences.**

विषय: हिंदी

प्र 1) निम्नलिखित गद्यांश को ध्यानपूर्वक पढ़कर प्रश्नों के उत्तर लिखिए-

एक बार एक गाँव में एक चोर घुस आया| गाँववाले चोर का पीछा करते-करते साधु महाराज के आश्रम तक पहुँचे| उन्होंने महाराज से पूछा, "महाराज ! अभी-अभी आपके आश्रम में तो कोई नहीं घुसा ? हम सब एक चोर को ढूँढ रहे हैं, चोरी का माल तो वह रास्ते में ही फेंक आया था, लेकिन हम उसे सज़ा देने के लिए ढूँढ रहे हैं |यह सुनते ही चोर जगतराम की घिग्गी बँध गई| वह भागने की सोच रहा था लेकिन रास्ता दिखाई ना दिया| उसकी स्थिति दयनीय हो गई थी| वह साधु महाराज की ओर निरीह नज़रों से देखने लगा | साधु महाराज के मन में जगतराम के प्रति दया की भावना जागी और उन्होंने गाँववालों से कहा, "यहाँ तो कोई नहीं आया|" गाँववालों ने जब जगतराम को घूरना शुरू किया, तो साधु महाराज ने कहा, "यह भक्त आश्रम में ही रहता है, और मेरा बहुत पुराना भक्त है|" इतना सुनकर गाँववाले साधु महाराज पर विश्वास कर वहाँ से चले गए|

(क) चोर का नाम क्या था ?

(ख) जगतराम ने कहाँ जाकर शरण ली थी ?

(ग) गाँववालो ने साधु महाराज से क्या पूछा?

(घ) साधु महाराज ने जगतराम को क्यों बचाया ?

(ङ) गद्यांश का उचित शीर्षक लिखिए |

शुद्ध वाक्य बनाइए

1. बोली / मीठी / हमारी / चाहिए / होनी

.....

2. ज़िम्मेदारी / प्रति / समाज / है / के / कुछ / हमारी

.....

3. कमीज़ / सफ़ेद / काला / पर / धब्बा / गया / लग

.....

4. पर्यटक / ने / मुझे / बचाया / से / एक / डूबने

.....

5. दिन / सब / छात्र / परीक्षा / के / थे / उपस्थित

.....

6. सुनकर / सभी / हँसी / चुटकुला / आ गई / को

प्र 1) निम्नलिखित वाक्यों में अविकारी शब्द छाँट कर लिखिए-

1) पुस्तक खरीदनी थी परंतु रुपए घर रह गए|

2) प्रदीप और अनंत अच्छे व्यापारी हैं |

3) सरदार भगत सिंह अर्थात बलिदान के प्रतीक |

4) बर्फ गिर रही है इसलिए रास्ते बंद है |

5) राधा की सुंदरता मानो सुख का सागर है |

6) चेतन के दाँत जैसे कि मोती के हैं|

7) प्रतिदिन कसरत करो ताकि स्वस्थ रहो |

8) भगवान का ध्यान करना चाहिए जिससे कि मन शांत रहे |

9) शाबाश! तुमने तो मेरी लाज रख ली |

10) अरे भाई! तुमने तो कमाल कर दिया|

प्र2) रिक्त स्थानों में उचित विस्मयादिबोधक शब्द लिखिए –

(1) .....यह तुम्हारी कविता थी ?

(2) .....मैं कल आ जाऊँगा |

(3) ..... जो एक भी गलत शब्द इस्तेमाल किया |

(4) ..... यहाँ तो बड़ा खतरा है |

(5)..... बड़ी दर्दनाक दुर्घटना है

निम्न वर्ग पहेली में बाँई ओर दिए निर्देश के अनुसार वर्ग पहेली पूरी करो –

1. वर्णों का समूह
2. ललाइन का पुल्लिंग शब्द
3. रात में गाँवों में रोशनी देने वाला
4. आँख का पर्यायवाची
5. ईद के पहले वाला महीना
6. दानेदार/फलियों वाली सब्ज़ी
7. राखी का त्योहार
8. वानर का तद्भव शब्द
9. विश्व का पर्याय
10. समुद्र का तत्सम्
11. अहं की भाववाचक संज्ञा
12. हंस का स्त्रीलिंग
13. नीला है कंठ जिसका

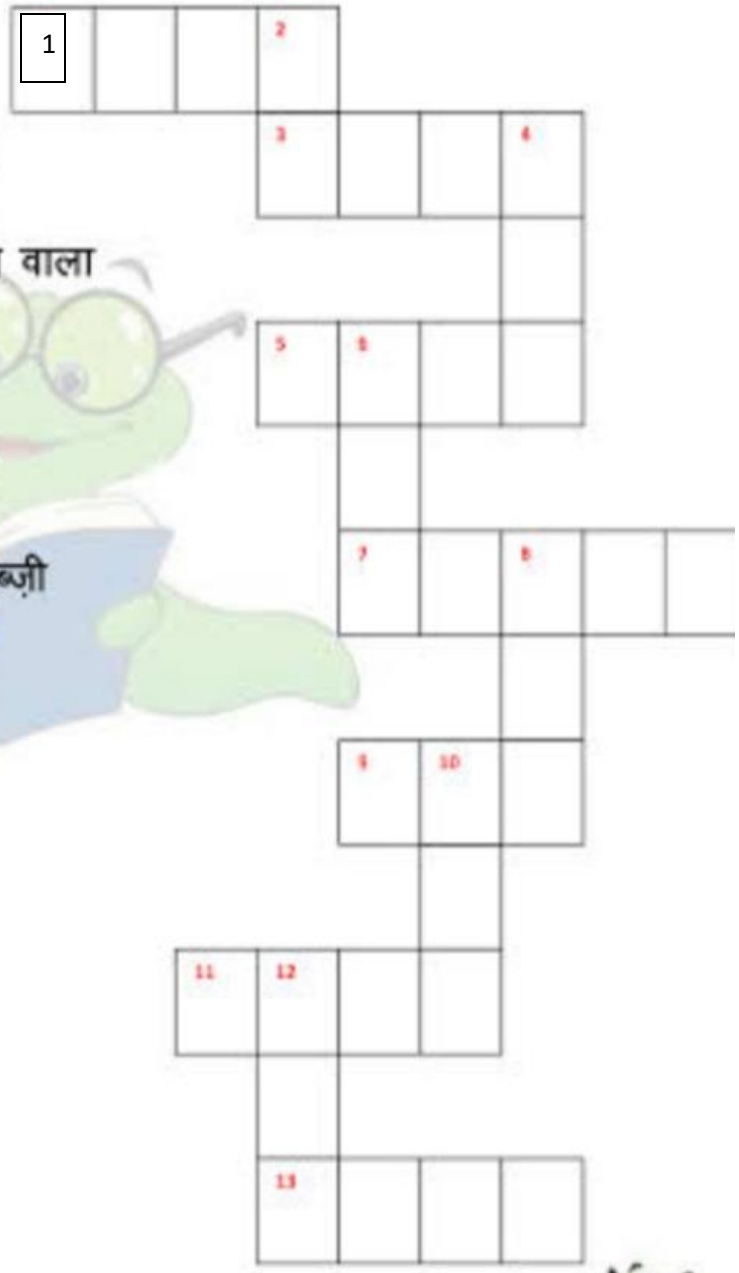

नीचे दिए शब्दकोश में से 10 त्योहारों के नाम खोजें ।

दिशा संकेत : →↓↘

गु	रु	पू	र्णि	मा	ओ	ण	म	ग	ण	गौ	र
रु	द	श	ह	रा	ई	द	क	र	वा	चौ	थ
ना	मु	ह	र्र	म	हा	वी	र	ज	यं	ती	या
न	छ	ठ	गो	न	हो	बि	सं	लो	भै	अ	त्रा
क	ती	दी	पा	व	ली	हू	क्रां	ह	या	क्ष	दे
ज	ज	न्मा	ष्ट	मी	र्द्ध	ध	ति	ड़ी	दू	य	वो
यं	ग	र	क्षा	ब	न्ध	न	व	रो	ज	तृ	त्था
ती	णे	बु	बै	सा	खी	ते	पू	र्णो	ना	ती	न
दु	श	द्ध	क्रि	ई	स्ट	र	•	जा	ग	या	ए
र्गा	च	पू	स	न	व	स	म्व	त	पं	ल	का
ष्ट	तु	र्णि	म	हा	शि	व	रा	त्रि	च	कु	द
मी	र्थी	मा	स	व	सं	त	पं	च	मी	म्भ	शी

Learning home work

पाठमाला पाठ :-9,10,11 के प्रश्न उत्तर अभ्यास सहित याद करो।

व्याकरण पाठ :-11 अविकारी अभ्यास सहित याद करो ।पाठ :-14 विराम चिन्ह अभ्यास सहित याद करो ।

कहानी

'लोभी किसान' और 'बुरी संगति का फल' याद करो ।

Subject-Maths

Day-1 :-Do the worksheet of Cross number.

Cross Number #1

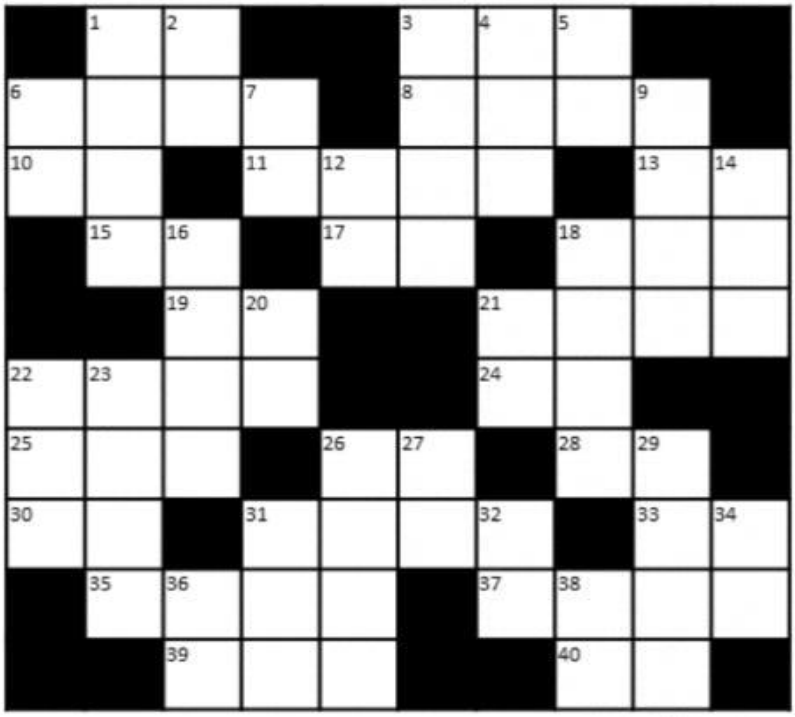

© puzzles-to-print.com

ACROSS

1. 22 – 9
3. 159 – 13
6. 465 + 750
8. 2329 + 3294
10. 25 – 10
11. 18833 – 9266
13. 20 – 7
15. 15 + 16
17. 120 – 24
18. 952 – 344
19. 99 – 40
21. 445 + 8975
22. 1496 + 930
24. 124 – 46
25. 1290 – 300
26. 98 – 44
28. 11 + 5
30. 27 + 40
31. 9284 – 2589
33. 44 – 10
35. 3292 – 768
37. 9 + 1616
39. 858 – 356
40. 1 + 10

DOWN

1. 710 + 543
2. 46 – 15
3. 297 + 1269
4. 235 + 232
5. 83 – 21
6. 15 - 4
7. 29 + 30
9. 5457 – 2355
12. 24 + 35
14. 560 – 180
16. 381 + 1139
18. 12346 + 5865
20. 27 + 69
21. 183 – 86
22. 338 – 42
23. 280 + 4692
26. 10786 - 5144
27. 27 + 22
29. 12200 – 5879
31. 687 – 67
32. 62 – 11
34. 21 + 24
36. 61 – 6
38. 17 + 44

Day-2

Solve as instructed:

a) Draw an angle of 105° and 65°.

b)..... angle forms when the hour hand and minute hand of a clock strike 1 O'clock.

c) identify whether the figure given below is a point,line segment, a line or a ray Write it's name.

d)Name and identify the type of angle from the given figure.

e)A ray has ..... end points.

Learn tables 2 to 10

Day-3

a) An acute angle measures more than ..... and less than .....

b) An ..... angle measures more than 90° and less than 180°.

c) A ..... angle measures 180°.

d) Draw an angle PQR=85°, What is the type of this angle?

e) Write the vertex of the given angle.Identify the types of the angle.

Learn tables of 11 and 12

Day-4

a) A ..... is the meeting point of two arms of an angle.

b) A straight angle measures.....

c)An acute angle measures less than .....

d) An angle of measure 90° is called a ..... angle.

e)Draw an angle ABC=35°,What is the type of this angle?

Learn tables of 13 and 14

Day-5 Solve :

a) A farmer has a square shaped land that has a 600 m long boundary. What is the perimeter and area of the land?

b) A cube has side 5 cm and a cuboid has length, breath and height equal to 5 cm ,6 cm and 3 cm respectively. which has more volume :The cube or the cuboid

c)

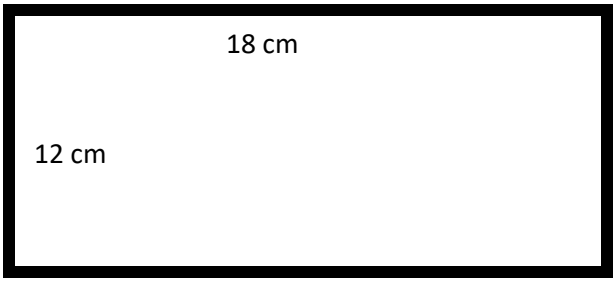

calculate the area of the given figure.

d) The area of a triangle with height 4 cm and base 5 cm is 9 sq.cm.(True/ False)

e)

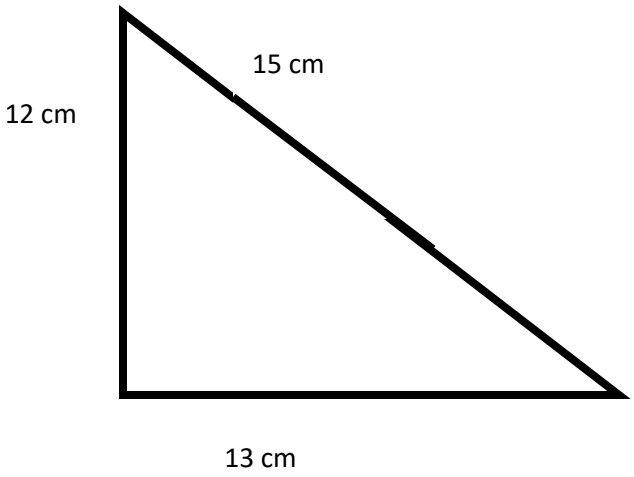

find the perimeter of the given shape.

<u>Learn tables of 15 and 16.</u>

Day-6

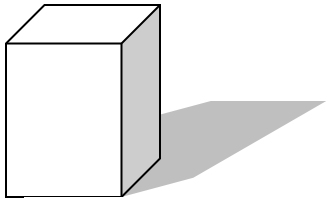

Solve: a) find the volume of given cube.

b)

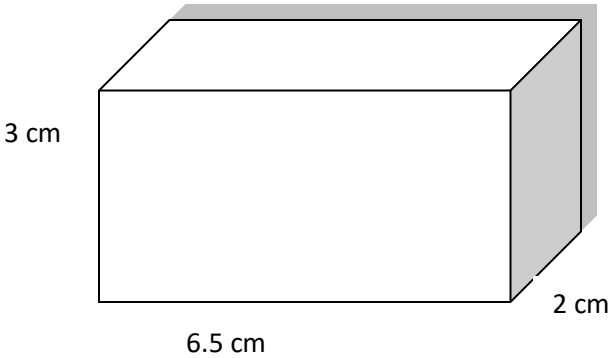

find the volume of given cuboid.

c) If a cube has side equal to 6 cm then what is its volume?

d) Shamit is painting one of the walls in his room. the wall which is rectangular, is 12 m long and 10 m high. What is the perimeter and area of this wall?

e) A square has one side equal to 50 cm. What is the perimeterof the square?

<u>Learn tables of 17 and 18.</u>

Day:7

a) If the height of a triangle is 8 cm and base is 3.5 cm. find it's area.

b) The volume of q which side is 11 cm is .....cm^3.

c) The ideal square with side is 14 m is..... cm^2.

d) the parameter for rectangle with length 30 m and breadth 12m is ..... meter.

e) The perimeter of a square with side 15 cm ..... Centimeter.

<u>Learn tables of 19 and 20</u>.

Day:8 (True/ False)

a) The normal human body temperature is 37°C

b) The boiling point of water is 100° c.

c) The freezing point of water is 10°C.

d) 4 hours 15 minutes after 9:20 a.m. is 1:35 a.m.

v)1 hour 10 minutes before 2:10 p.m. is 1:00 p.m.

<u>Learn Tables of 21 and 22</u>

Day:9

Solve:

a) Chetan starts his homework at 7:30 p.m. and it gets over in 1 hour 30 minutes. At what time he finishes his homework?

b) convert 720 minutes into seconds.

c) convert 580 minutes into hours and minutes.

d) Add 16hours 39 minutes and 18hours 46 minutes.

e) subtract 4 hours 34 minutes from 19 hours 13 minutes.

<u>Learn tables of 23 and 24.</u>

Day-10 Solve:

a) Teena's final exam is 3 hours long .If it starts at 10:30 am,by what time should she finish the exam?

b)Kunal has 15 days of extra classes starting from October 18.What is the last day of the extra classes?

c)Geeta's summer vacation started on March 27 and ended onMay 28.How long was her vacation?

d)28800 seconds is ..... hours.

e)11minutes 30 seconds= ..... Seconds <u>Learn tables 21 to 25</u>

Subject - Social studies

Chapter 10 (The Freedom Struggle) Part 2

Chapter 11 Travel and Communication

***Do work sheet 2, 4and 5of chapter 10 in your work book.**

*** Do work sheet 1,4 and 5 of chapter 11 in your work book.**

*** Write and learn State and Capitals and Union Territories in your practice notebook.**

Learning work

Write and learn word meaning, very short question answers, short question answers and long question answers of chapter 10 and 11

Subject- Computer

Learning Work

Day 1:- Learn book exercise of Chapter- 8 , 9.

Day 2:- Learn very short question answer of Chapter-8 , 9

Day 3:- Learn and Write shortcut keys in Holiday Homework Notebook.

Day 4:- Write the steps to make a PPT in Holiday Homework Notebook.

Day 5 :- Learn short question answer of Chapter-7,8.

Subject- Science

Q1.

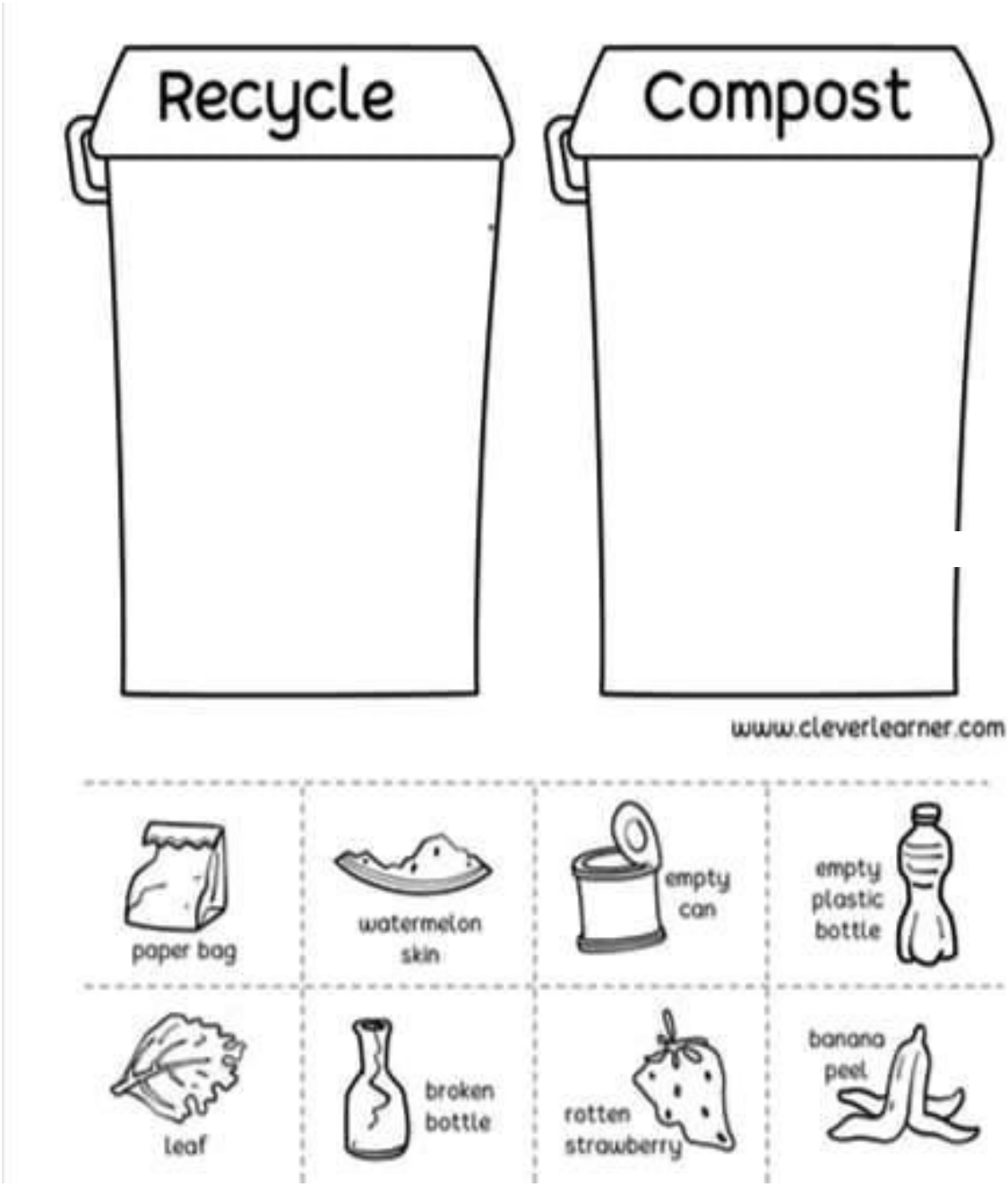

Identify the different waste and mention their names in their bins.

2.

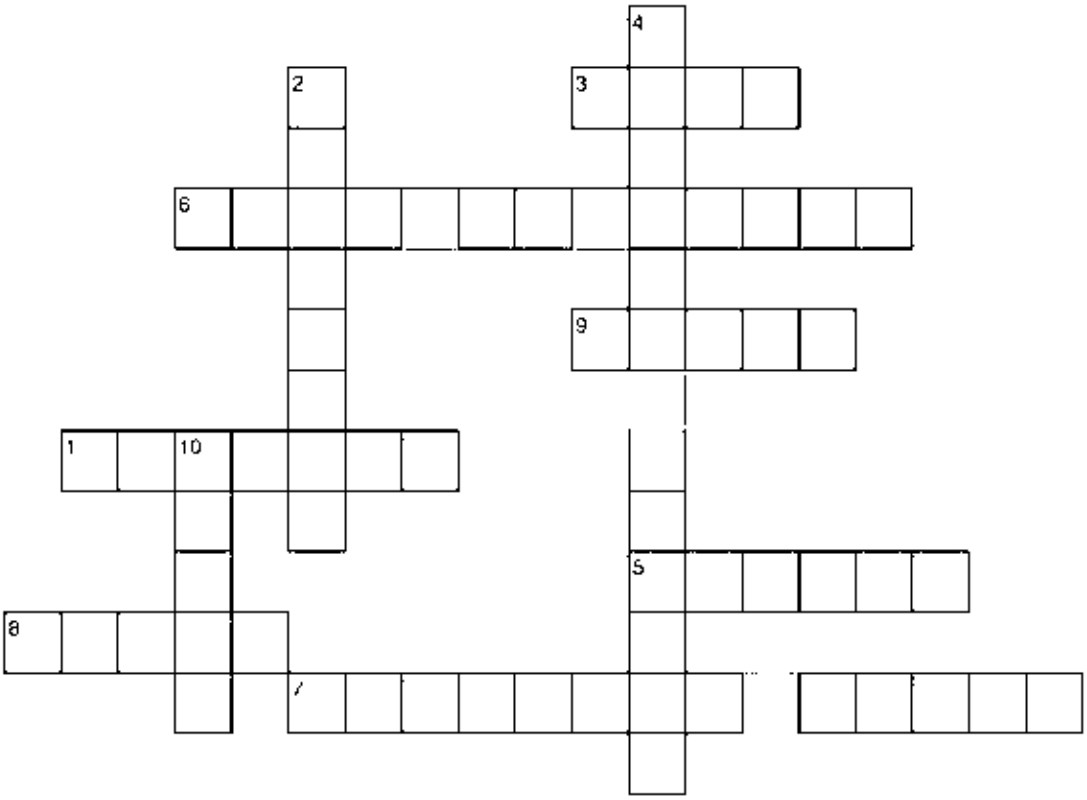

Solve the cross word puzzles

Across

1. In a first class lever, the _____ is in the middle
3. In a second class lever, the _____ is in the middle
5. In a third class lever, the _____ is in the middle
6. Example of a third class lever
7. A _____ moves things up or down
8. A _____ holds things together or lifts things
9. A _____ cuts or spreads open an object apart

Down

2. Example of a first class lever
4. Example of a second class lever
10. A _____ lifts or moves loads

Forces and Energy

1.

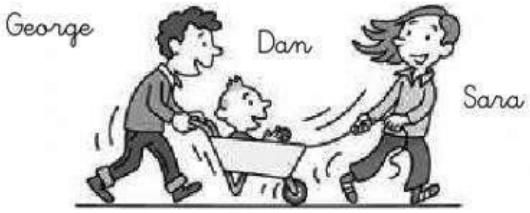

Look at the pictures and answer the questions.

A. Who is pushing?_____ Who is pulling? _____

B. What direction is the wheelbarrow going in ?

Draw ⟸ or ⟹

2. What can forces do? Complete.

shape	faster	break

A. Forces can _____ objects.

B. Forces can change an object's _____.

C. Forces can make things move _____.

3. Read and write T (true) or F (false).

A. Magnets cannot move objects without touching them. ____

B. A magnet will attract a ball of plasticine. ____

C. A magnet will attract a paper clip. ____

4.

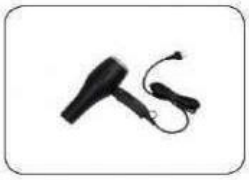

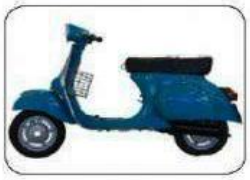

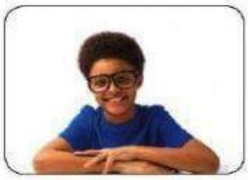

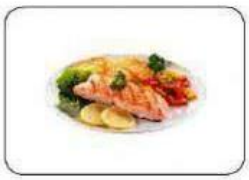

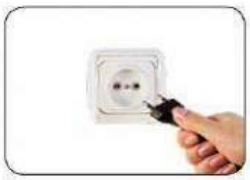

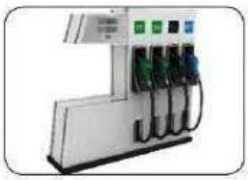

What energy source do they need? Match. Then, write electricity, food or petrol.

5. Unscramble the letters to find the name of the force that holds objects to the Earth and makes objects fall to the ground.

ravigyt

6.

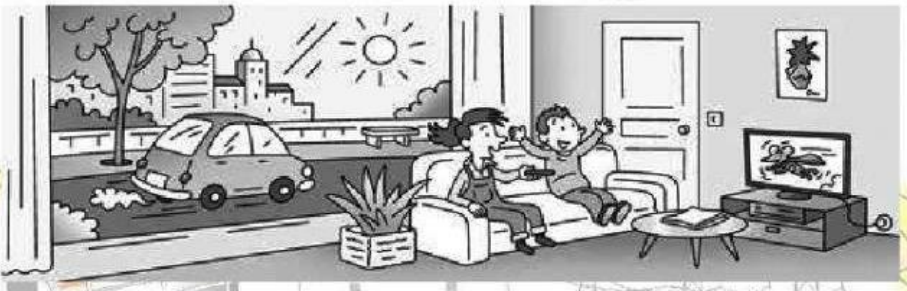

Look at the picture and answer the questions.

sunlight petrol electricity

A. What source of energy does the car need? _____

B. What source of energy does the television need? _____

C. Name the renewable source of energy. _____

SparkleBox © Copyright 2007. SparkleBox Teacher Resources (www.sparklebox.co.uk)

1. Fill in the blanks.

a. Earth exerts a _____ force on us.

b. The radio is a source of _____energy.

c. Many simple machines apply_____ force on the object.

d._____ is the main source of heat energy.

2. Choose the correct word.

a. When you lift your books from the desk you apply (muscular / frictional) force.

b. When we switch on a bulb, electrical energy is changed into (solar/light) energy.

c. The greater the force, the (lowest / fastest) will be the speed.

3. Define.

a. Force

b. Work

c. Energy

4. Think and answer.

a. What will happen, if there were no gravitational force?

b. Can you name the energy possessed by a stone at the top of a mountain?

Learning work:-

Learn word meaning, very short question answer , short question answer, long question answer of Chapter-11(Force and energy) and chapter-12(Waste disposal)

Subject- G.k

Learn These Questions

1.What is the capital of India?

Answer: New Delhi

2. Which planet is known as the "Red Planet"?

Answer: Mars

3. What is the largest mammal in the world?

Answer: The blue whale

4. How many continents are there in the world?

Answer: Seven

5. What is the largest ocean on Earth?

Answer: The Pacific Ocean

6. Who wrote "Romeo and Juliet"?

Answer: William Shakespeare

7. What is the tallest mountain in the world?

Answer: Mount Everest

8. What is the largest animal on Earth?

Answer: The blue whale

9. What is the national flower of Japan?

Answer: Cherry Blossom

10. Which gas do plants absorb from the atmosphere?

Answer: Carbon dioxide

11. What is the smallest planet in our solar system?

Answer: Mercury

12. What is the closest star to Earth?

Answer: The Sun

13. Who painted the Mona Lisa?

Answer: Leonardo da Vinci

14. What is the largest bird in the world?

Answer: The ostrich

15. What is the Earth's natural satellite?

Answer: The Moon

16. Which animal is known as the "King of the Jungle"?

Answer: Lion

17. What is the process of a caterpillar changing into a butterfly called?

Answer: Metamorphosis

18. What is the chemical symbol for water?

Answer: H2O

19. Who invented the light bulb?

Answer: Thomas Edison

20.

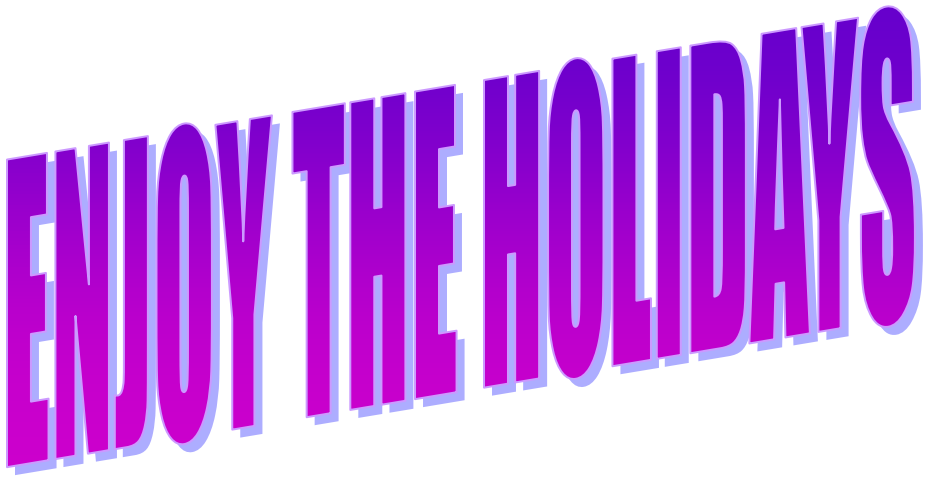

What is the largest reptile in the world?

Answer: The saltwater crocodile